MATHS WIZARD

Time

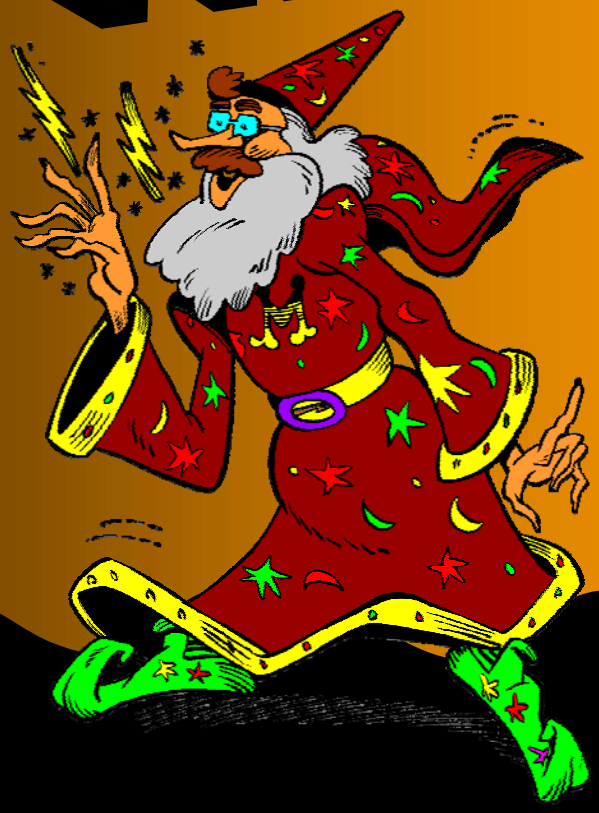

TEACH YOUR CHILDREN WELL

Paul Mason Karen Mason

TEACH YOUR CHILDREN WELL

Copyright © 2009 – 2014 by Paul and Karen Mason

Published by:
Teach Your Children Well
Wauchope NSW 2446 AUSTRALIA

teachyourchildrenwell.com.au

email: Paul@teachyourchildrenwell.com.au

Karen@teachyourchildrenwell.com.au

Sample Booklet

NOTE: This is just a sample booklet. It ONLY CONTAINS A SMALL NUMBER OF PAGES from the COMPLETE BOOKLET.

Copyright: This booklet (in printed or electronic format) is protected by copyright.

TEACH YOUR CHILDREN WELL

Copyright © 2009 – 2014 by Paul and Karen Mason

Published by:
Teach Your Children Well
Wauchope NSW 2446 AUSTRALIA

teachyourchildrenwell.com.au

email: Paul@teachyourchildrenwell.com.au

Karen@teachyourchildrenwell.com.au

Copyright: This booklet (in printed or electronic format) is protected by copyright.

Copying for educational purposes:
The purchaser of this book is permitted to make copies for their family.

If an individual copy is purchased by a teacher or educational institution, you are permitted to make enough copies for one whole class.

If purchased by a tutor or organization providing tutoring services, you are permitted to make enough copies for all your students that you individually tutor.

This booklet is part of the

MATHS WIZARD

Series

Time Maths Wizard

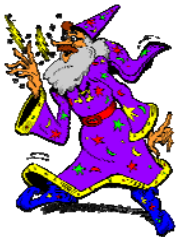

Pre-test 1 and Post-test 1	Clocks to the hour (O'clock)
Pre-test 2 and Post-test 2	Clocks to 30 min
Pre-test 3 and Post-test 3	Clocks to 15 min
Pre-test 4 and Post-test 4	Clocks to 10 min
Pre-test 5 and Post-test 5	Clocks to 5 min
Pre-test 6 and Post-test 6	Clocks to 1 min
	<u>What time WILL IT BE / WAS IT -</u>
Pre-test 1 and Post-test 1	Whole hour and half hours
Pre-test 2 and Post-test 2	Differences to 10 min
Pre-test 3 and Post-test 3	Differences using hours and minutes

Clocks 1 – 6	Focusing on O'clock times
Clocks 7 – 12	Focusing on 30 min intervals
Clocks 13 - 18	Focusing on 15 min intervals
Clocks 19 - 24	Focusing on 10 min intervals
Clocks 25 - 30	Focusing on 5 min intervals
Clocks 31 – 36	Focusing on 1 min intervals
Clocks 37 – 42	Difference between times in 30 min
Clocks 43 – 48	Difference between times in 10 min
Clocks 49 - 54	Difference between times in 1 min

Outcomes

- Understanding how to convert times between digital and analog clocks
- Calculating differences in time between two given times

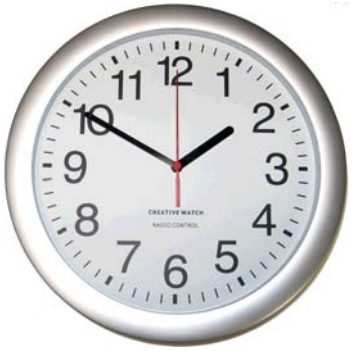

Name: Date:

Mixed Clocks - Pre-test 1 (O'Clock)

Why didn't the ocean say hello? Because it waves.

Are we there yet? How much longer? I'm bored!

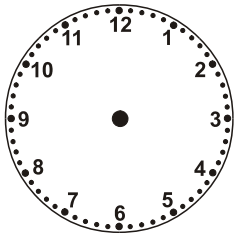

1 1:00

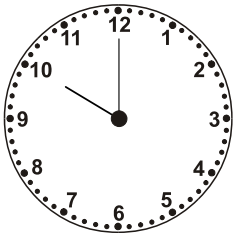

2 _____

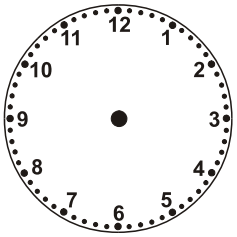

3 11:00

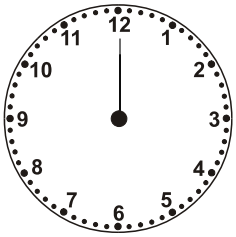

4 _____

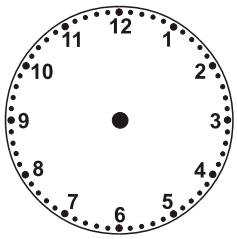

5 9:00

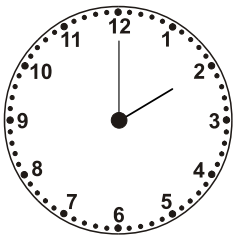

6 _____

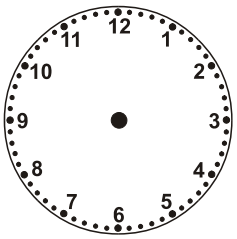

7 5:00

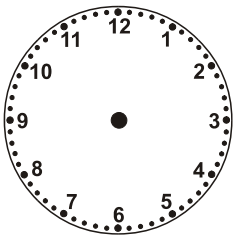

8 8:00

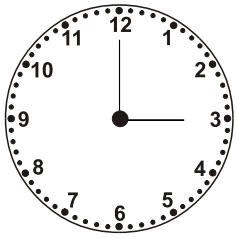

9 _____

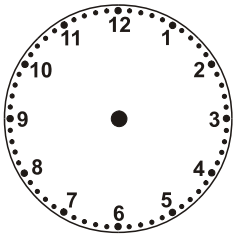

10 7:00

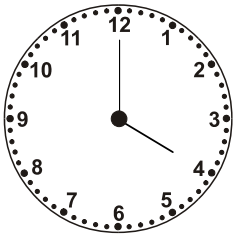

11 _____

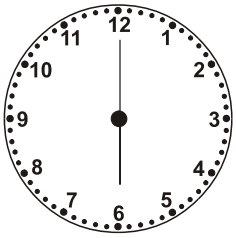

12 _____

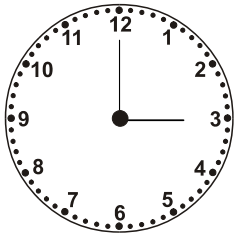

13 _____

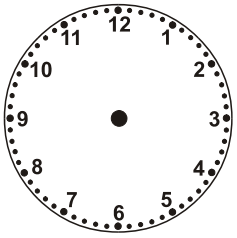

14 2:00

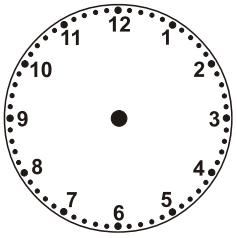

15 11:00

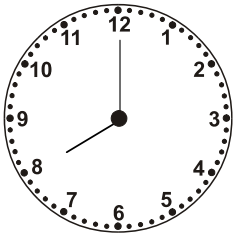

16 _____

© www.teachyourchildrenwell.com.au

Score:

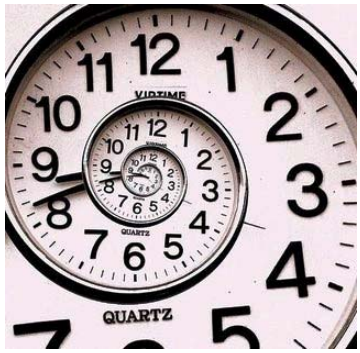

Name: Date:

Mixed Clocks - Pre-test 2 (Half past)

What is a history teacher's favourite fruit? Dates!

Are we there yet? How much longer? I'm bored!

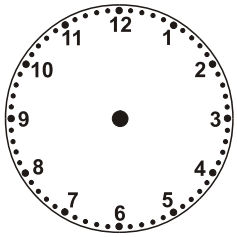

1 11:00

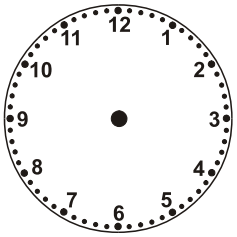

2 6:00

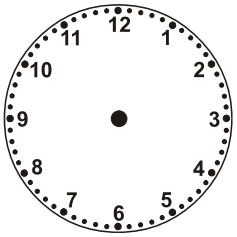

3 12:00

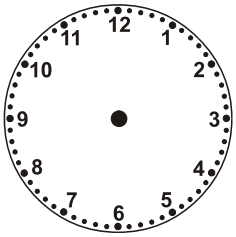

4 3:00

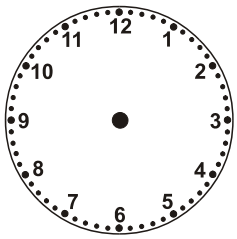

5 10:00

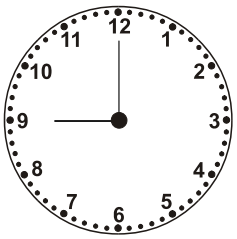

6 _____

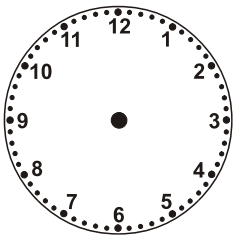

7 5:30

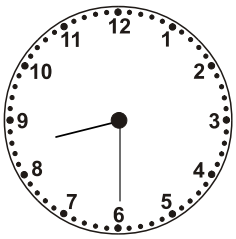

8 _____

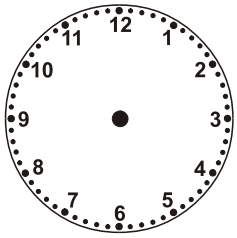

9 11:30

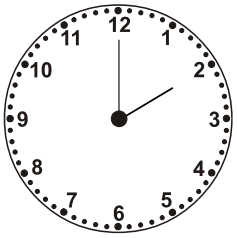

10 _____

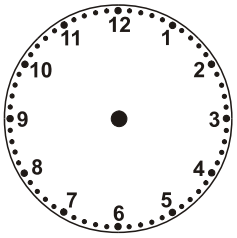

11 4:30

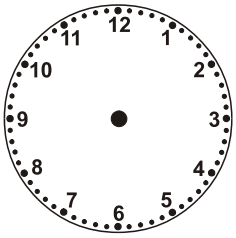

12 8:00

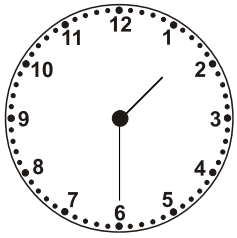

13 _____

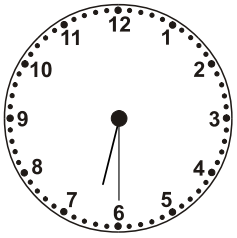

14 _____

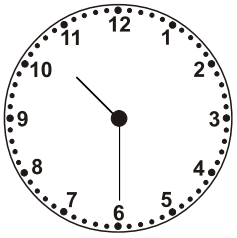

15 _____

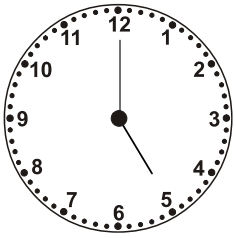

16 _____

© www.teachyourchildrenwell.com.au

Score:

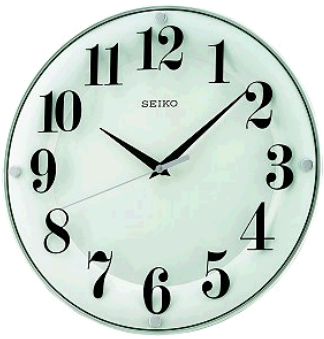

Name: Date:

Mixed Clocks - Pre-test 3 (15 min)

Why did the frog go to the hospital? To keep from croaking!

Are we there yet? How much longer? I'm bored!

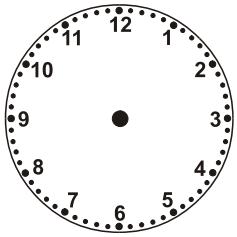

1 2:30

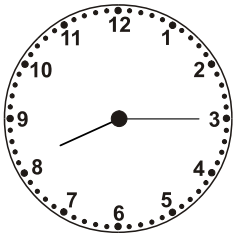

2 _____

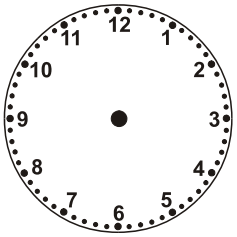

3 9:45

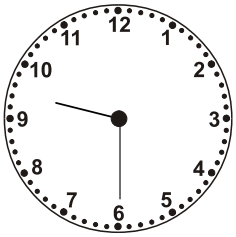

4 _____

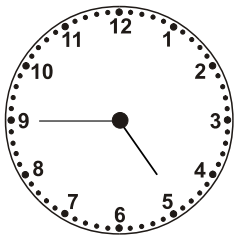

5 _____

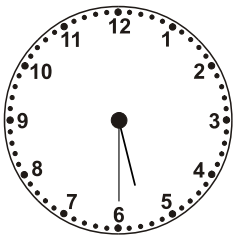

6 _____

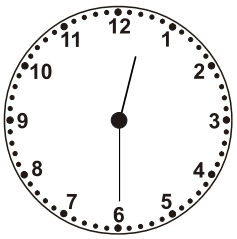

7 _____

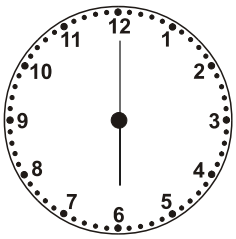

8 _____

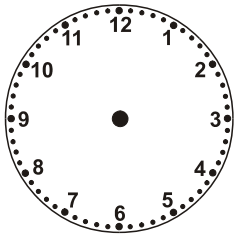

9 6:45

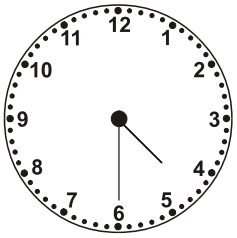

10 _____

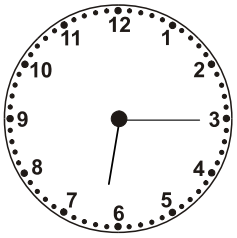

11 _____

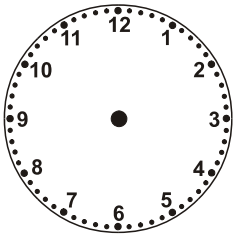

12 10:45

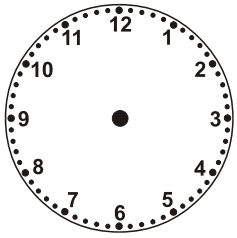

13 11:45

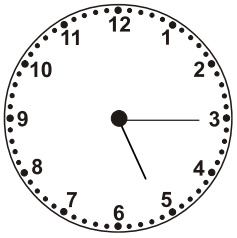

14 _____

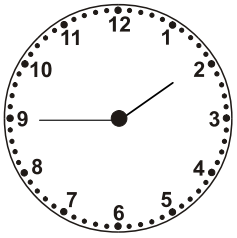

15 _____

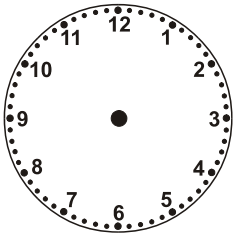

16 6:30

© www.teachyourchildrenwell.com.au

Score:

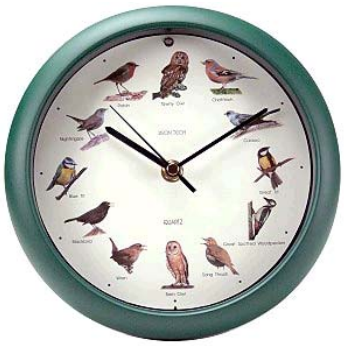

Name: Date:

Mixed Clocks - Pre-test 4 (10 min)

How did the praying mantis uncover the caterpillar's secret plans? She bugged his phone.

Are we there yet? How much longer? I'm bored!

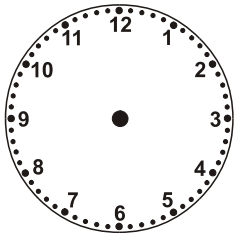

1 9:30

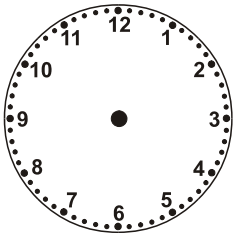

2 6:50

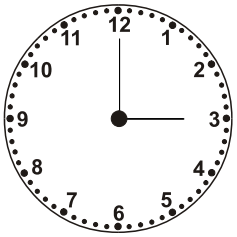

3 _____

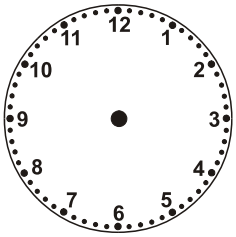

4 8:40

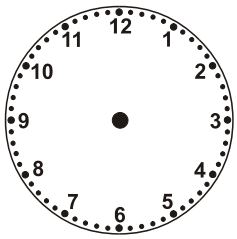

5 4:00

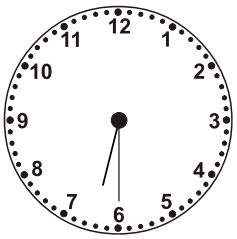

6 _____

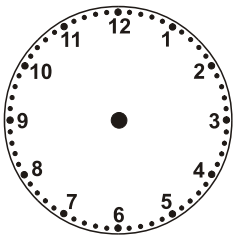

7 9:50

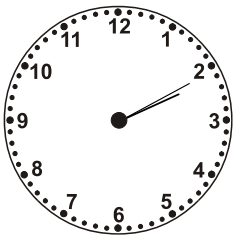

8 _____

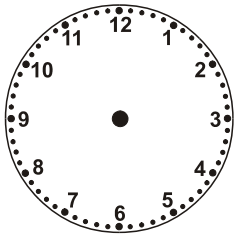

9 9:10

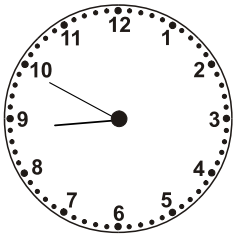

10 _____

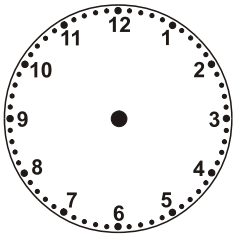

11 5:20

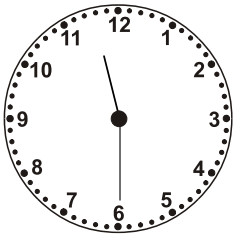

12 _____

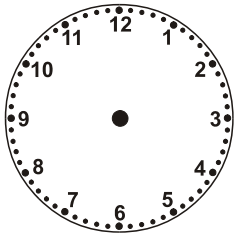

13 2:40

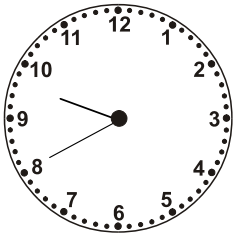

14 _____

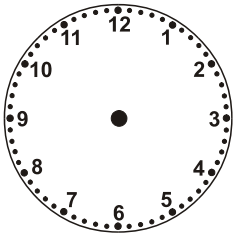

15 3:50

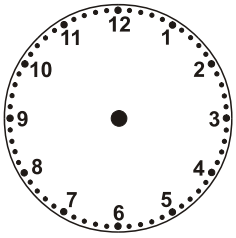

16 1:50

© www.teachyourchildrenwell.com.au

Score:

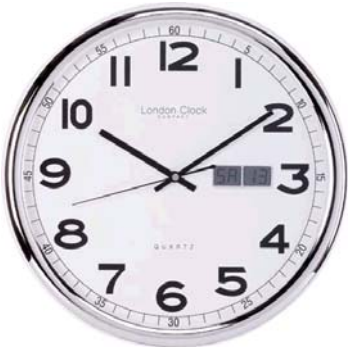

Name: Date:

Mixed Clocks - Pre-test 5 (5 min)

Why do bees have sticky hair? Because they have honey combs!

Are we there yet? How much longer? I'm bored!

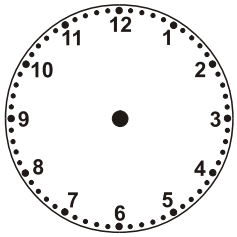

1 12:30

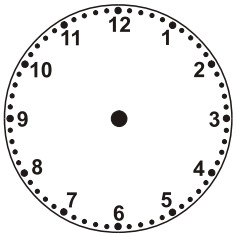

2 5:10

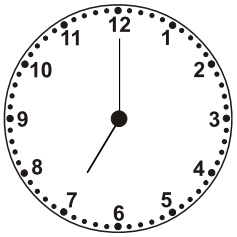

3 _____

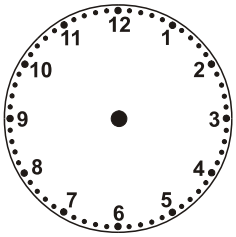

4 7:05

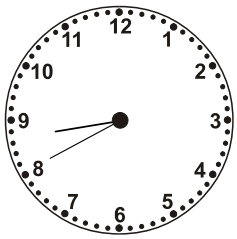

5 _____

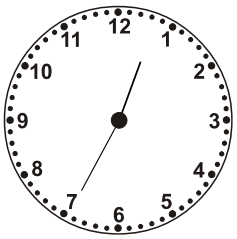

6 _____

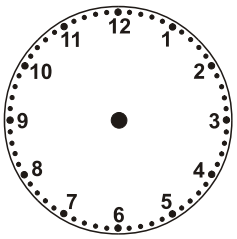

7 9:55

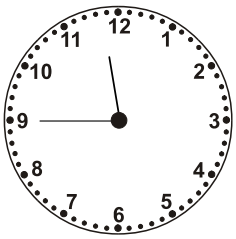

8 _____

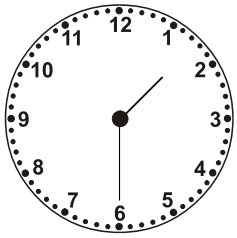

9 _____

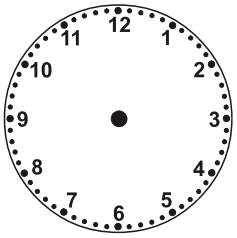

10 12:20

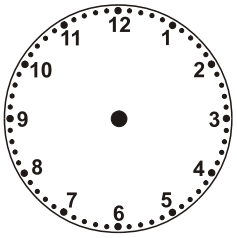

11 9:30

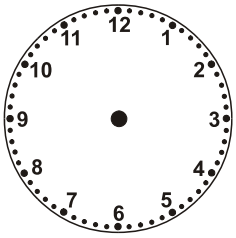

12 11:10

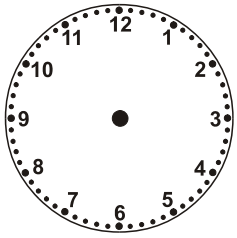

13 12:10

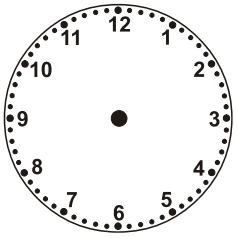

14 4:15

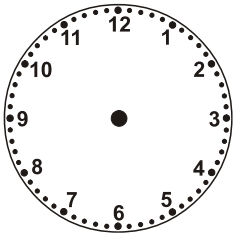

15 2:25

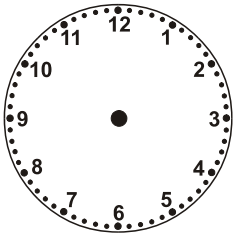

16 6:50

© www.teachyourchildrenwell.com.au

Score:

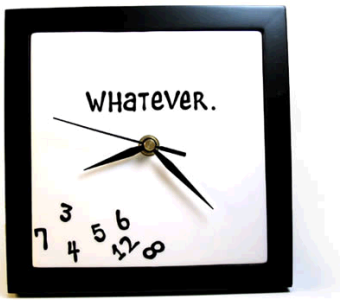

Name: Date:

Mixed Clocks - Pre-test 6 (1 min)

How do you tell which end of a worm is the head? Tickle it in the middle and see which end laughs!

Are we there yet? How much longer? I'm bored!

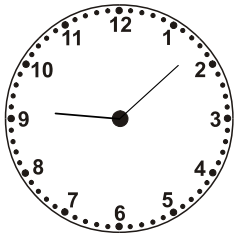

1 _____

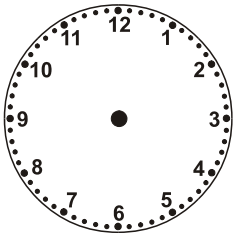

2 4:43

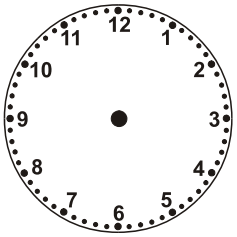

3 12:57

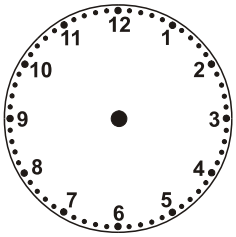

4 2:26

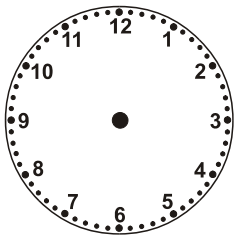

5 8:33

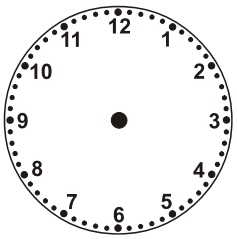

6 12:20

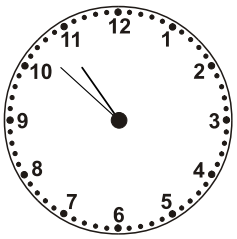

7 _____

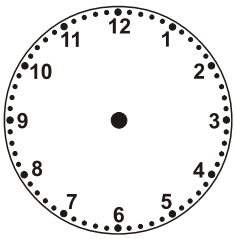

8 6:59

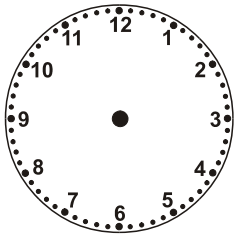

9 7:59

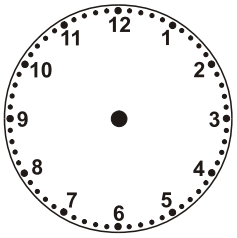

10 3:15

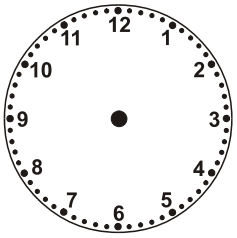

11 7:52

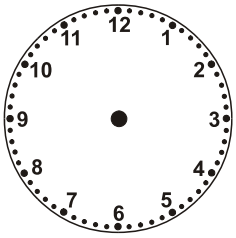

12 3:41

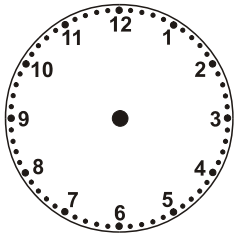

13 1:04

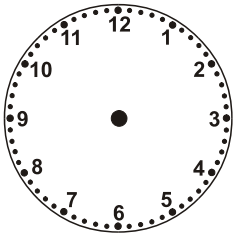

14 3:47

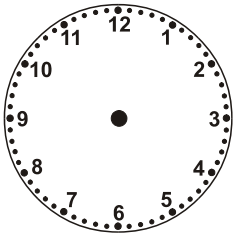

15 11:23

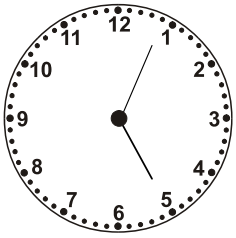

16 _____

© www.teachyourchildrenwell.com.au

Score:

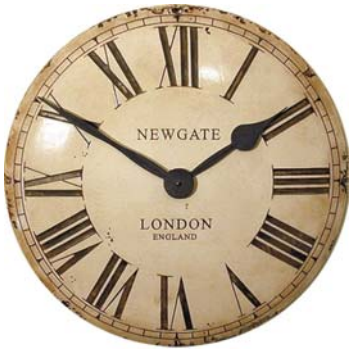

Name: Date:

Digital to Analog - No: 2 (O'Clock)

What does a cow read every morning? A Moospaper!

DRAW the hour hand and the minute hand on each clock.

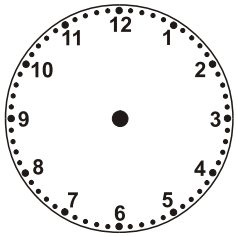

1 2:00

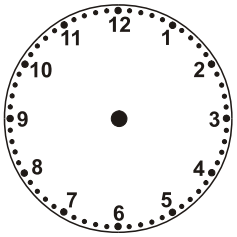

2 1:00

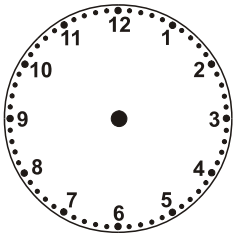

3 9:00

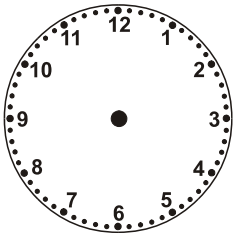

4 8:00

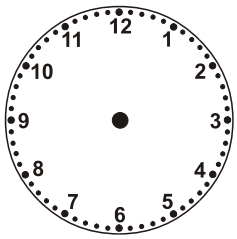

5 6:00

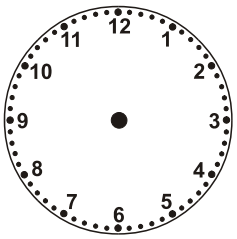

6 5:00

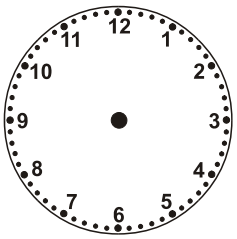

7 4:00

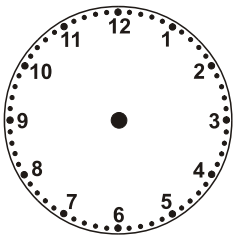

8 3:00

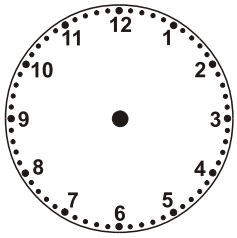

9 11:00

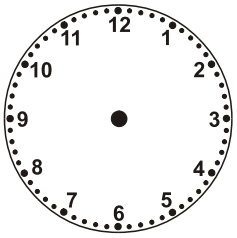

10 7:00

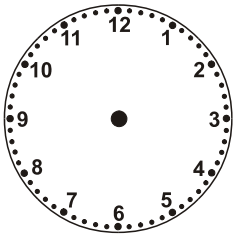

11 12:00

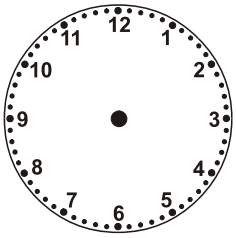

12 10:00

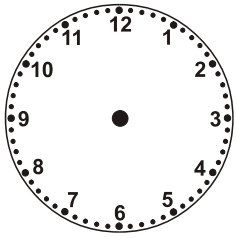

13 2:00

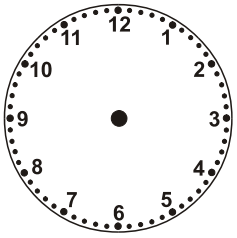

14 7:00

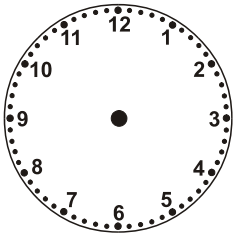

15 1:00

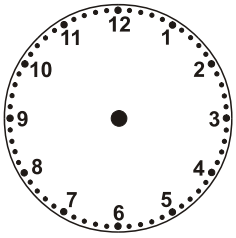

16 7:00

© www.teachyourchildrenwell.com.au

Score:

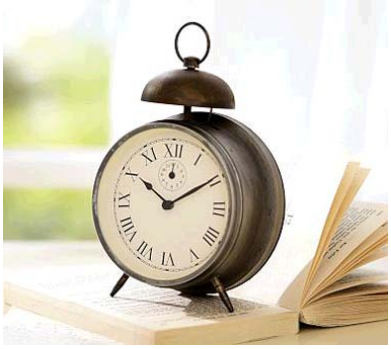

Name: Date:

Analog to Digital - No: 9 (Half Hour)

How did the praying mantis uncover the caterpillar's secret plans? She bugged his phone.

WRITE down the time in digital form.

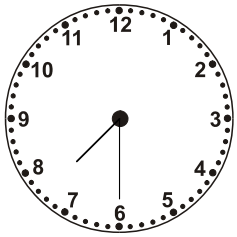

1 _____

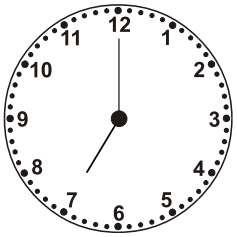

2 _____

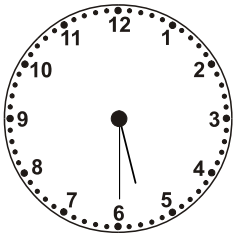

3 _____

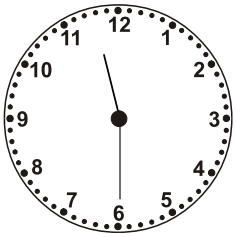

4 _____

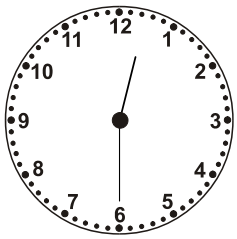

5 _____

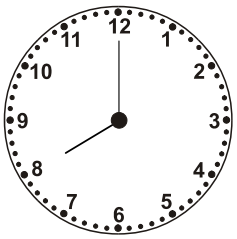

6 _____

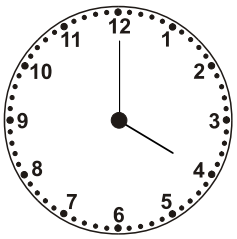

7 _____

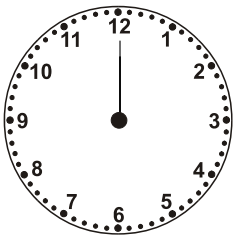

8 _____

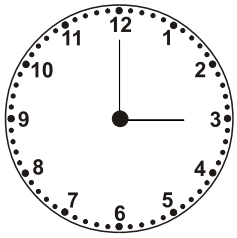

9 _____

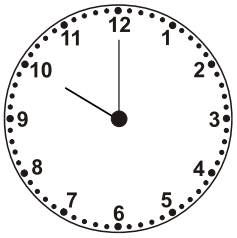

10 _____

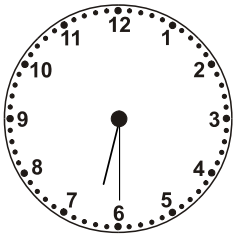

11 _____

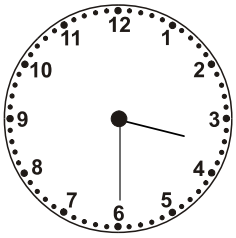

12 _____

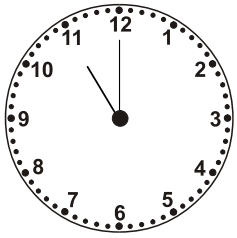

13 _____

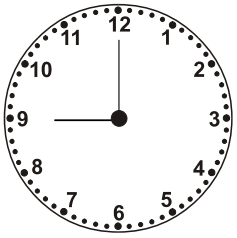

14 _____

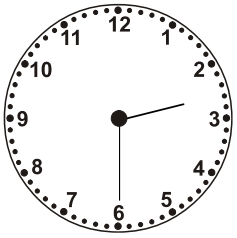

15 _____

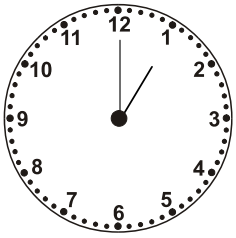

16 _____

© www.teachyourchildrenwell.com.au

Score:

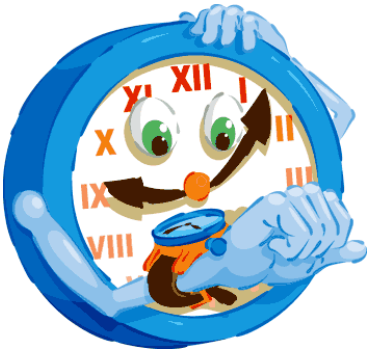

Name: Date:

What time? Pre Test 1 (30/60 min)

Why was six afraid of seven? Because seven, eight, nine!

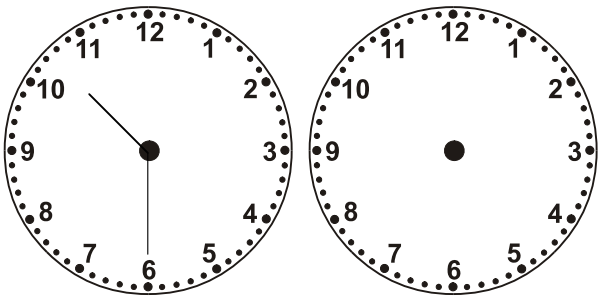

1 What time will it be in 6 hr 30 min ?

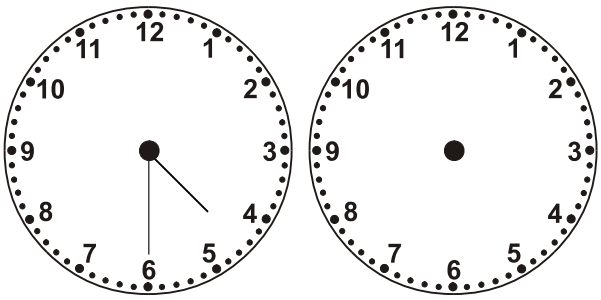

2 What time will it be in 10 hr ?

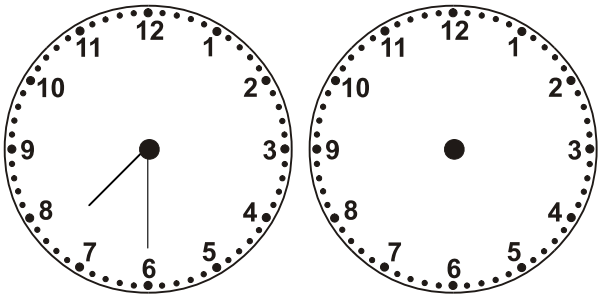

3 What time will it be in 9 hr ?

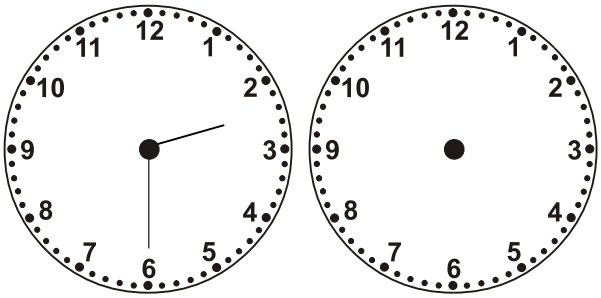

4 What time was it 4 hr ago?

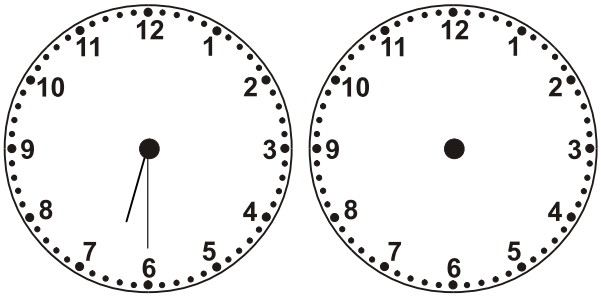

5 What time will it be in 8 hr 30 min ?

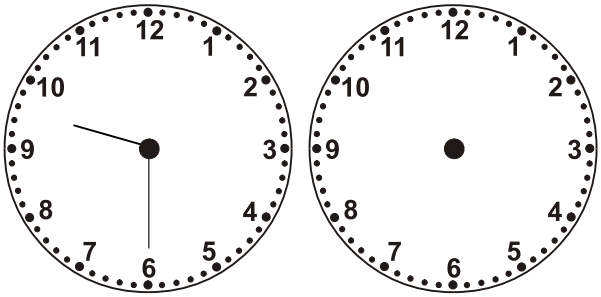

6 What time will it be in 3 hr 30 min ?

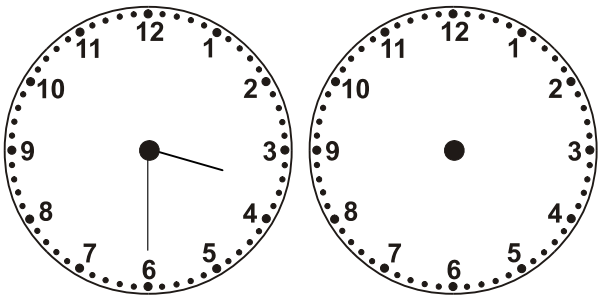

7 What time will it be in 2 hr ?

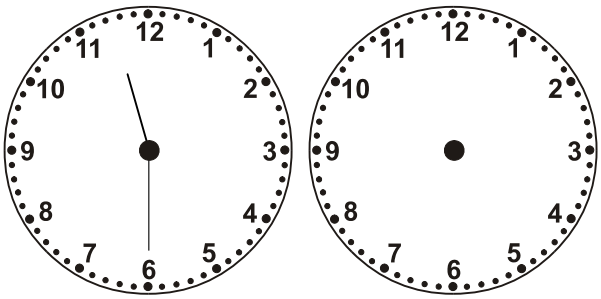

8 What time will it be in 7 hr 30 min ?

© www.teachyourchildrenwell.com.au

Score:

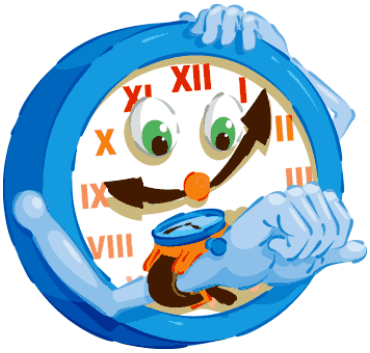

Name: Date:

What time? Pre Test 2 (10 min)

How do you stop rabbits digging up your garden? Easy - take their spades away!

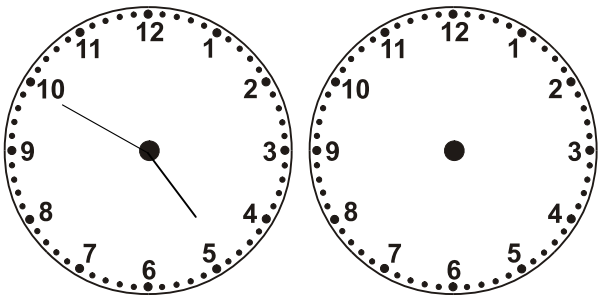

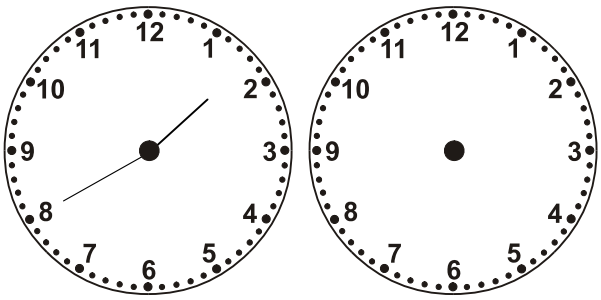

1 What time was it 11 hr 50 min ago?

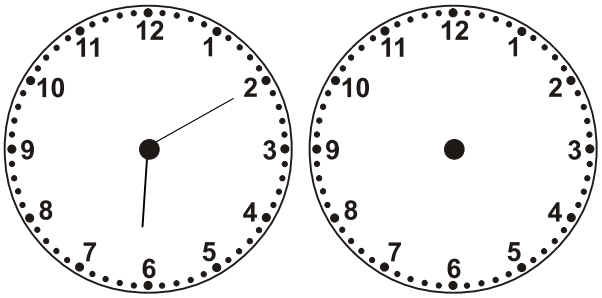

2 What time will it be in 2 hr 30 min ?

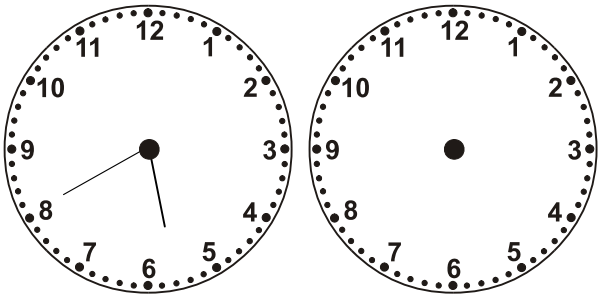

3 What time was it 4 hr 50 min ago?

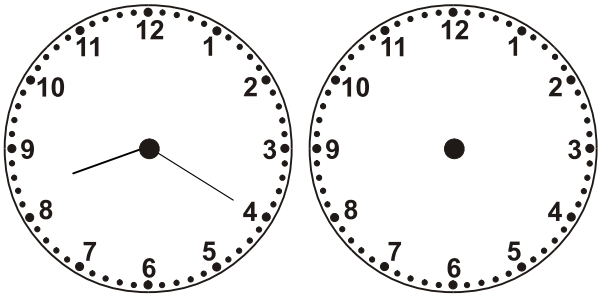

4 What time will it be in 10 hr ?

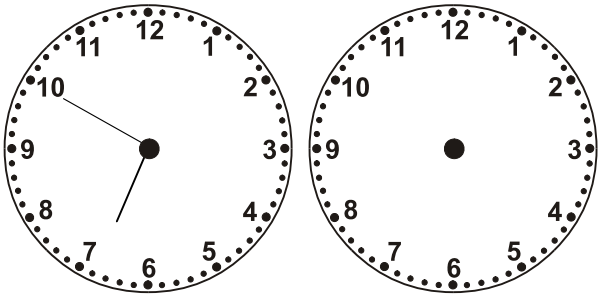

5 What time was it 5 hr 40 min ago?

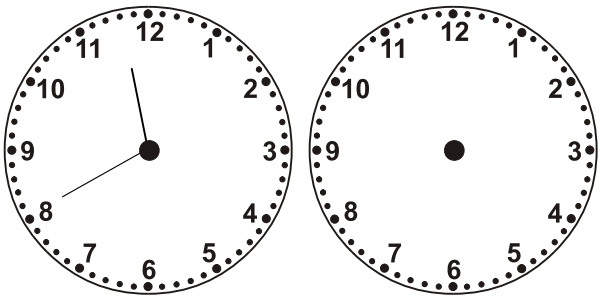

6 What time was it 8 hr ago?

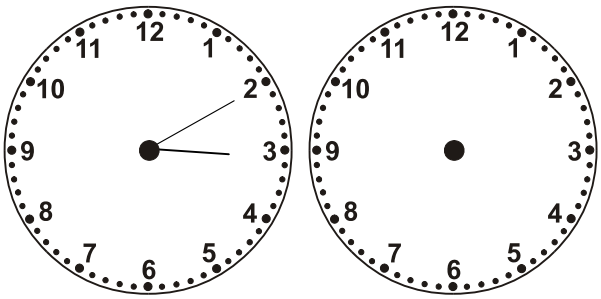

7 What time was it 7 hr ago?

8 What time was it 3 hr 30 min ago?

© www.teachyourchildrenwell.com.au

Score:

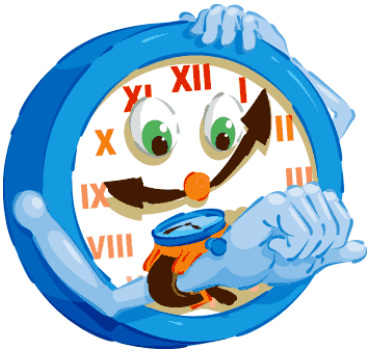

Name: Date:

What time? Pre Test 3 (1 min)

What does a cow read every morning? A Moospaper!

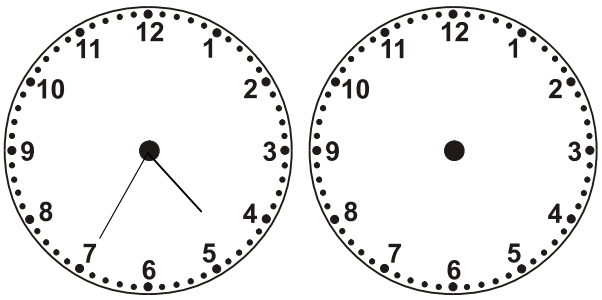

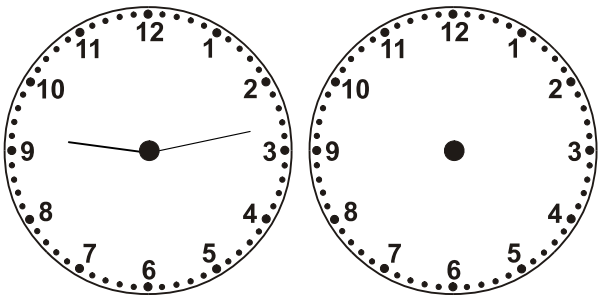

1 What time will it be in 7 hr 8 min ?

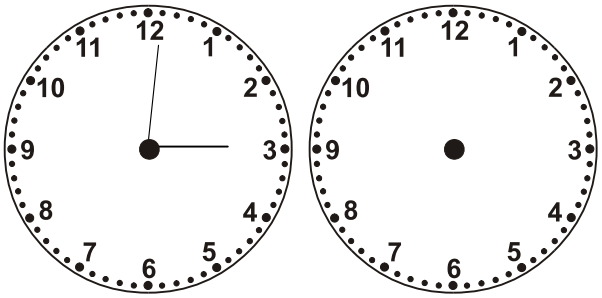

2 What time was it 8 hr 39 min ago?

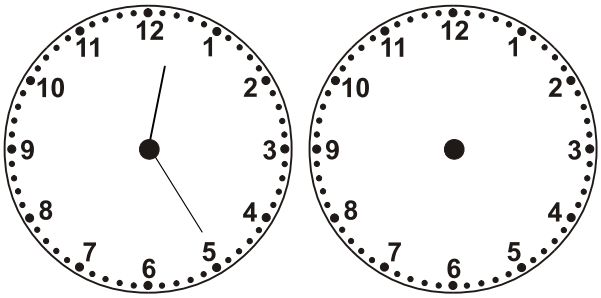

3 What time will it be in 3 hr 59 min ?

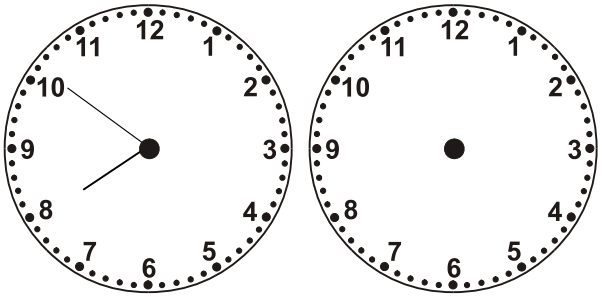

4 What time will it be in 6 hr 15 min ?

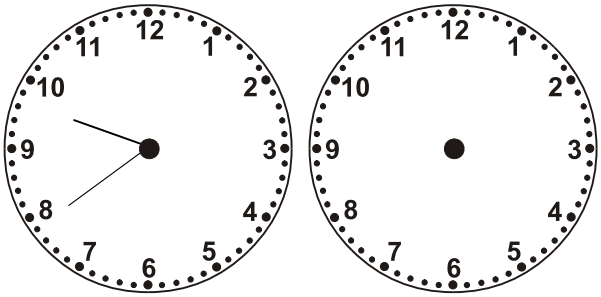

5 What time will it be in 10 hr 54 min ?

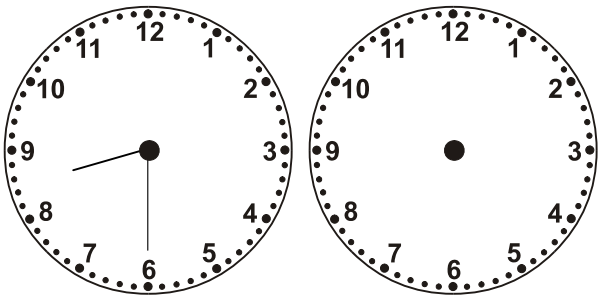

6 What time was it 11 hr 4 min ago?

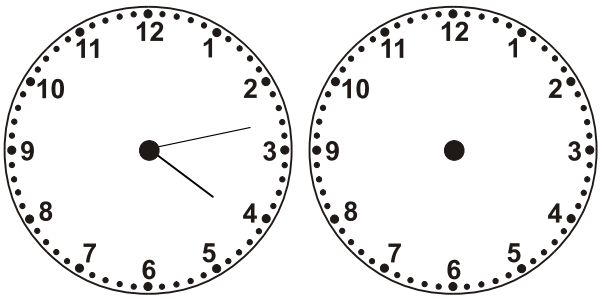

7 What time was it 5 hr 55 min ago?

8 What time will it be in 4 hr 14 min ?

© www.teachyourchildrenwell.com.au

Score:

Name: Date:

Mixed Clocks - Pre-test 1 (O'Clock)

Why didn't the ocean say hello? Because it waves.

Are we there yet? How much longer? I'm bored!

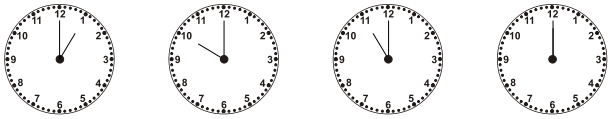

1. 1:00
2. 10:00
3. 11:00
4.

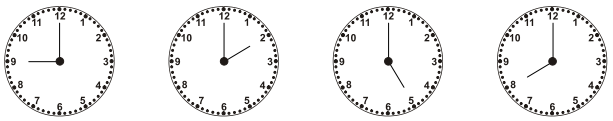

12:00

5. 9:00
6. 2:00
7. 5:00
8. 8:00

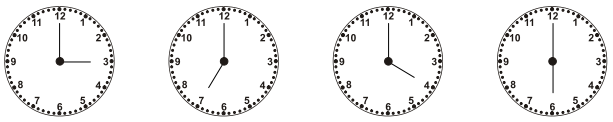

9. 3:00
10. 7:00
11. 4:00
12. 6:00

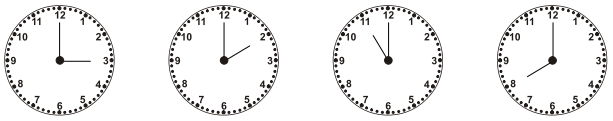

13. 3:00
14. 2:00
15. 11:00
16. 8:00

© www.teachyourchildrenwell.com.au

Score:

Name: Date:

Mixed Clocks - Pre-test 2 (Half past)

What is a history teacher's favourite fruit? Dates!

Are we there yet? How much longer? I'm bored!

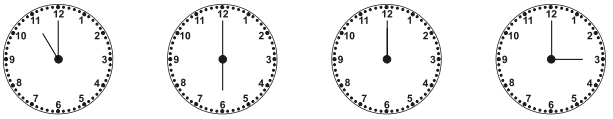

1. 11:00
2. 6:00
3. 12:00
4. 3:00

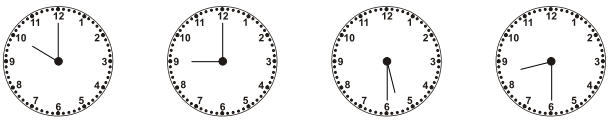

5. 10:00
6. 9:00
7. 5:30
8. 8:30

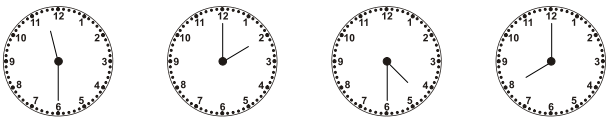

9. 11:30
10. 2:00
11. 4:30
12. 8:00

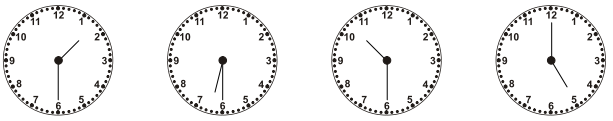

13. 1:30
14. 6:30
15. 10:30
16. 5:00

© www.teachyourchildrenwell.com.au

Score:

Name: Date:

Mixed Clocks - Pre-test 3 (15 min)

Why did the frog go to the hospital? To keep from croaking!

Are we there yet? How much longer? I'm bored!

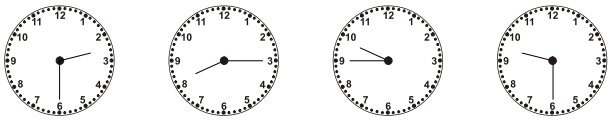

1. 2:30
2. 8:15
3. 9:45
4. 9:30

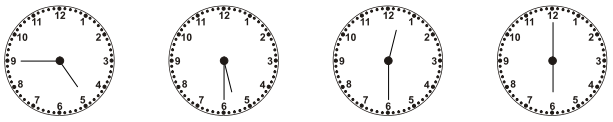

5. 4:45
6. 5:30
7. 12:30
8. 6:00

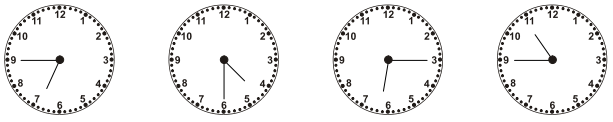

9. 6:45
10. 4:30
11. 6:15
12. 10:45

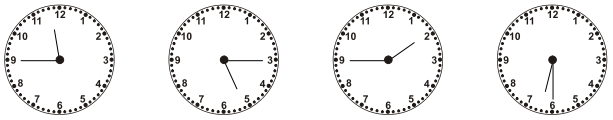

13. 11:45
14. 5:15
15. 1:45
16. 6:30

© www.teachyourchildrenwell.com.au

Score:

Name: Date:

Mixed Clocks - Pre-test 4 (10 min)

How did the praying mantis uncover the caterpillar's secret plans? She bugged his phone.

Are we there yet? How much longer? I'm bored!

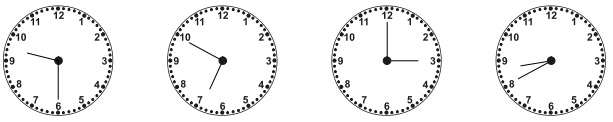

1. 9:30
2. 6:50
3. 3:00
4. 8:40

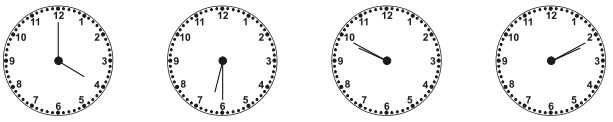

5. 4:00
6. 6:30
7. 9:50
8. 2:10

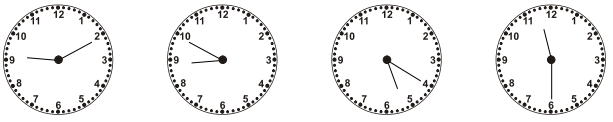

9. 9:10
10. 8:50
11. 5:20
12. 11:30

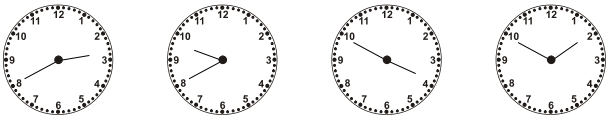

13. 2:40
14. 9:40
15. 3:50
16. 1:50

© www.teachyourchildrenwell.com.au

Score:

Name: _____

Clocks - Scores

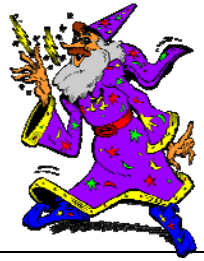

	Score		Score		Score
Pre-test 1		Worksheet 13		Worksheet 31	
Pre-test 2		Worksheet 14		Worksheet 32	
Pre-test 3		Worksheet 15		Worksheet33	
Pre-test 4		Worksheet 16		Worksheet34	
Pre-test 5		Worksheet 17		Worksheet35	
Pre-test 6		Worksheet 18		Worksheet36	
Worksheet 1		Worksheet 19			
Worksheet 2		Worksheet 20		**Post-test 1**	
Worksheet 3		Worksheet 21		**Post-test 2**	
Worksheet 4		Worksheet 22		**Post-test 3**	
Worksheet 5		Worksheet 23		**Post-test 4**	
Worksheet 6		Worksheet 24		**Post-test 5**	
Worksheet 7		Worksheet 25		**Post-test 6**	
Worksheet 8		Worksheet 26			
Worksheet 9		Worksheet 27			
Worksheet 10		Worksheet 28			
Worksheet 11		Worksheet 29			
Worksheet 12		Worksheet 30			

Name: _____

What Time? - Scores

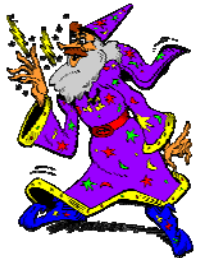

	Score		Score		Score
Pre-test 1		Worksheet 50			
Pre-test 2		Worksheet 51			
Pre-test 3		Worksheet 52			
		Worksheet 53			
		Worksheet 54			
Worksheet 37		**Post-test 1**			
Worksheet 38		**Post-test 2**			
Worksheet 39		**Post-test 3**			
Worksheet 41					
Worksheet 42					
Worksheet 43					
Worksheet 44					
Worksheet 45					
Worksheet 46					
Worksheet 47					
Worksheet 48					
Worksheet 49					